1. Which chord correctly spells an E♭ major chord in root position?

A. B. C. D.

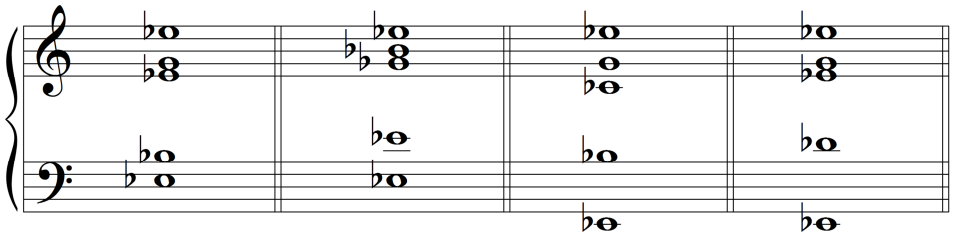

2. Which chord correctly spells a C♯ diminished chord in first inversion?

A. B. C. D.

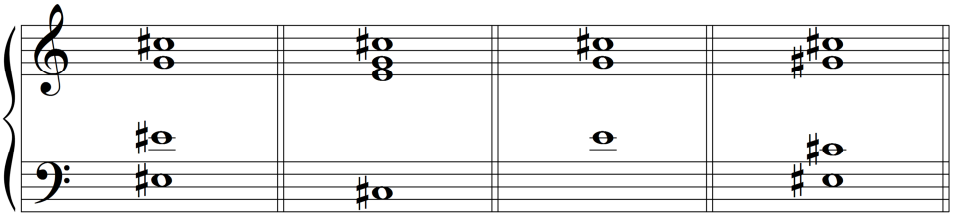

3. Which chord correctly spells an B♭ minor chord in second inversion?

A. B. C. D.

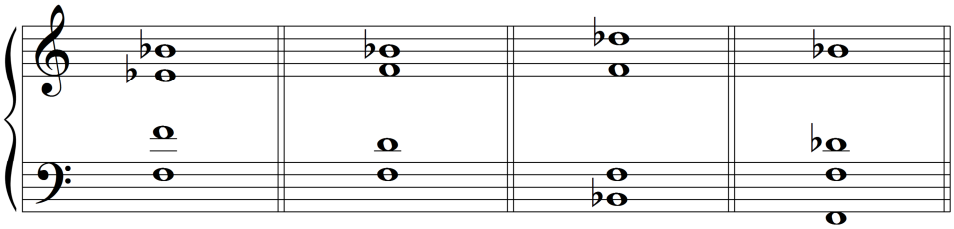

4. Which chord is ***not*** in second inversion?

A. B. C. D.

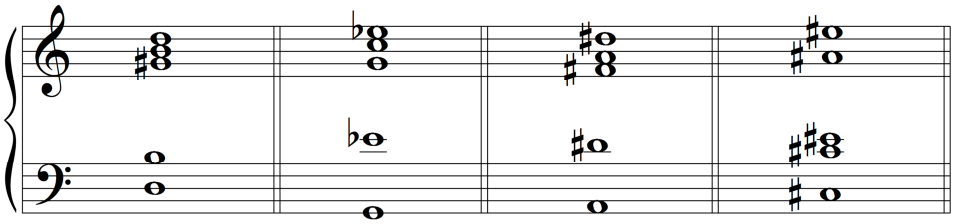

Use the following example to answer questions 5 – 7.

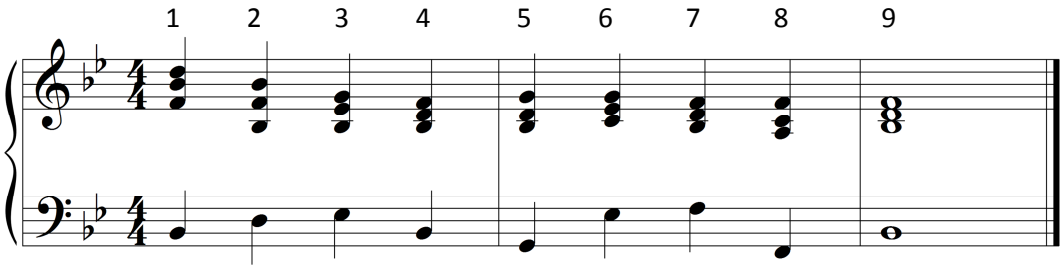

5. Chord 5 could be described as which of the following.

a. G minor in root position

b. G major in 1st inversion

c. Gm7 in root position

d. B♭ minor with G in the bass

6. Which statement is true?

a. Chords 3 and 6 are inverted.

b. Chords 7 and 8 are inverted.

c. Chords 6 and 7 are inverted.

d. Chords 2 and 3 are inverted.

7. What is the quality of chord 7?

a. major

b. minor

c. diminished

d. augmented