


A. Identify each triad with a chord name written above the staff.



B. Identify each triad with a chord name written above the staff.



C. Some of these chords are inverted. Identify each triad with a chord name written above the staff. Use "slash" notation to indicate the bass note *if* the chord is inverted. Beneath the staff identify the inversion. The first one is done for you.



D. Identify each triad with a chord name written above the staff. Assume there is one chord per measure. All are in root position.

